Class : 1 **Mathematics**

1. Choose the correct option.

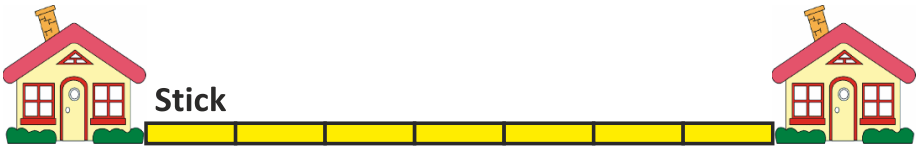

The distance between the two houses is _____ sticks.

(A) 5 (B) 6 (C) 7 (D) 8

2.

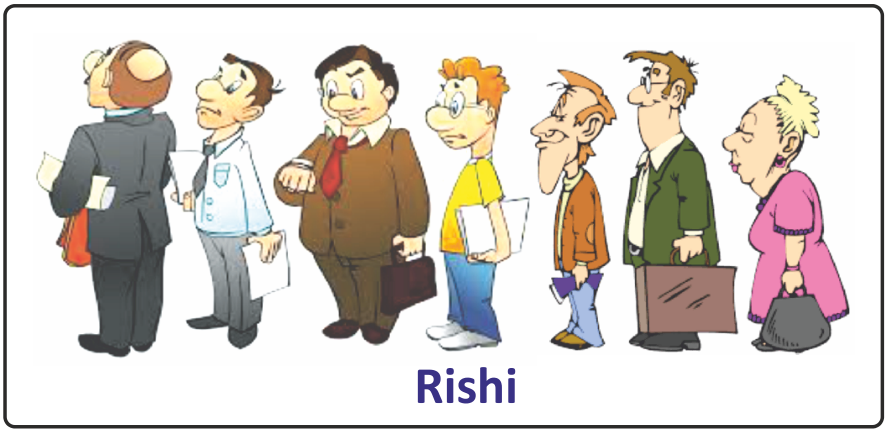

What is the position of Rishi in the line ?

(A) 5th (B) 3rd (C) 4th (D) 2nd

3.

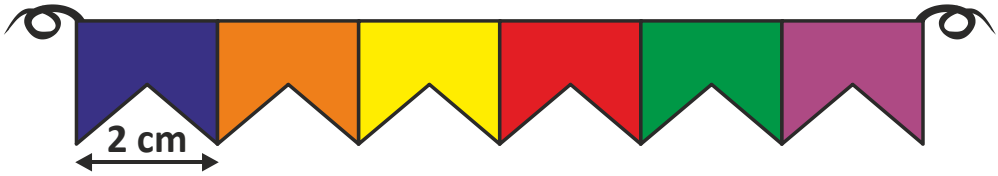

What is the length of the garland ?

(A) 10 cm (B) 6 cm (C) 8 cm (D) 12 cm

4. Which container holds more quantity of water ?

(A) 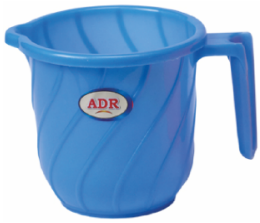

(B) 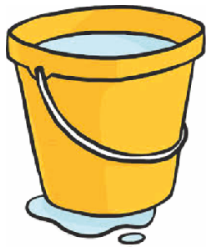

(C) 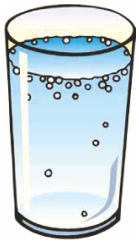

(D) 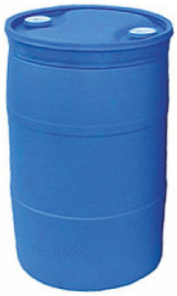

5.

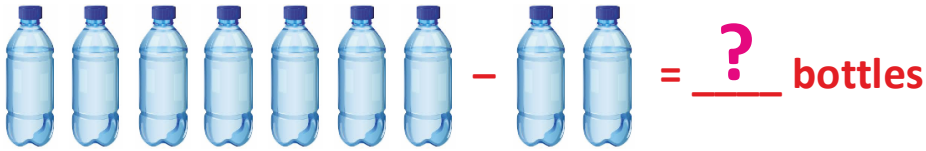

Choose the number that replaces the question mark.

(A) 4 (B) 5 (C) 6 (D) 3

6.

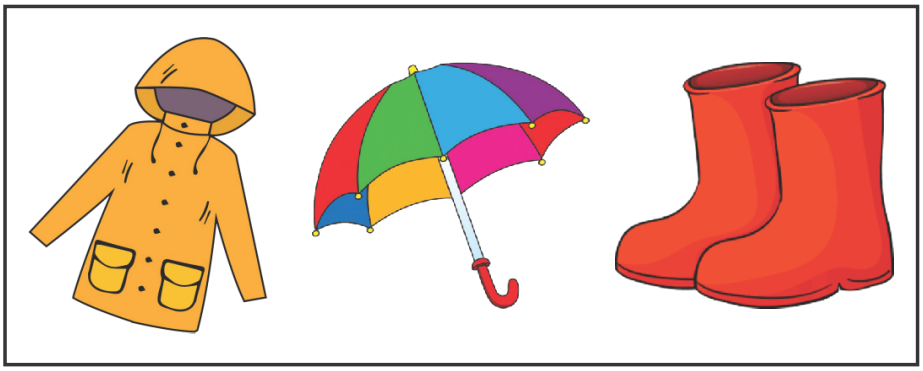

In which season are these items used ?

(A) Summer season (B) Rainy season

(C) Winter season (D) Both (A) and (C)

7. Which of these is a climber ?

(A) 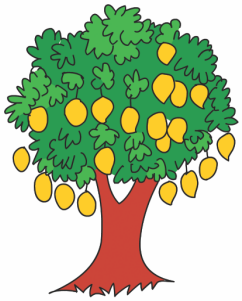

(B) 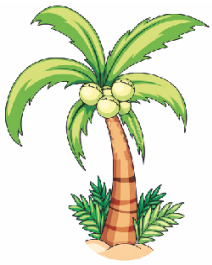

(C) 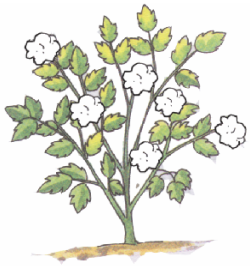

(D) 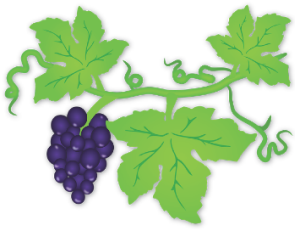

8. Complete the given correlation.

Rose : Shrubs : : Mango : ?

(A) Tree (B) Climber (C) Shrubs (D) Herbs

9. **Which option does not move on its own ?**

(A) 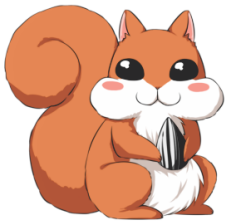

(B) 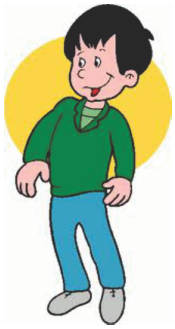

(C) 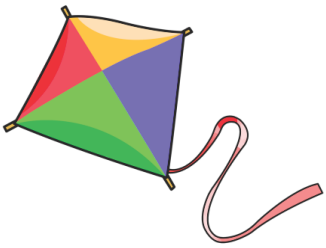

(D) 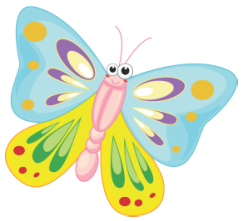

10. **Which option gives us heat and light ?**

(A) 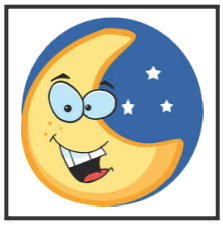

Moon

(B) 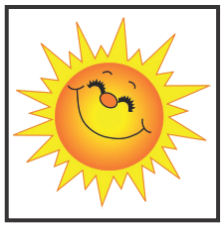

Sun

(C) 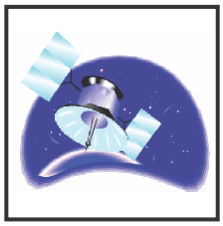

Satellite

(D) 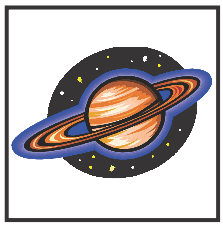

Planet

UNIFIED COUNCIL

An ISO 9001:2008 Certified Organisation

nstse

Test • Assess • Achieve

NATIONAL LEVEL SCIENCE TALENT SEARCH EXAMINATION

Solutions for Class : 1

MATHEMATICS

1. **(C)** The distance between the two houses is 7 sticks.
2. **(C)** Rishi takes 4th place in the line.
3. **(D)** Total length of garland = 6 × 2 = 12 cm.
4. **(D)** Among all option D is correct.
5. **(B)** 7 bottles – 2 bottles = 5 bottles.

GENERAL SCIENCE

6. **(B)** Raincoat, umbrella and gumboots are worn during rainy season.
7. **(D)** Grapevine is a climber.
8. **(A)** Rose : Shrub : : Mango : Tree
9. **(C)** A kite is a non-living thing that does not move.
10. **(B)** The sun gives us heat and light.